The best way to find the area of these irregular shapes is…

Using the Addition Method	Using the Addition Method
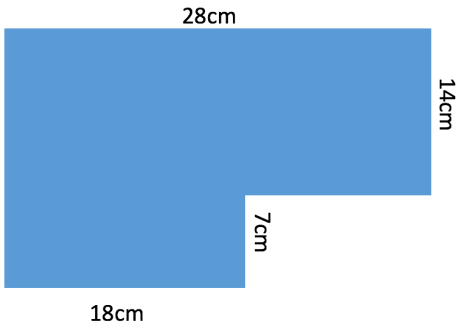	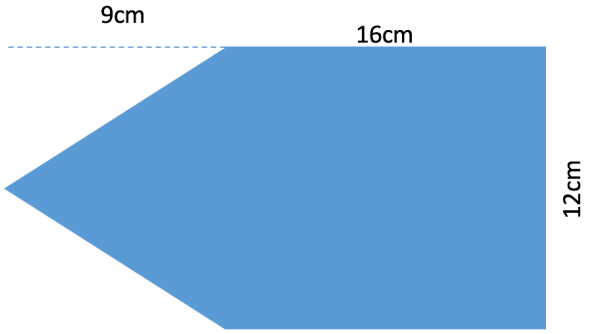
Using the Subtraction Method	Using the Subtraction Method

Using the Addition Method	Using the Addition Method
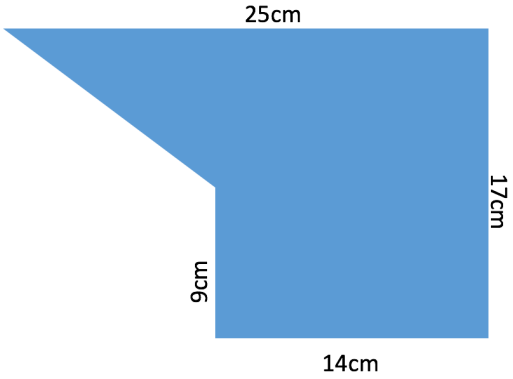	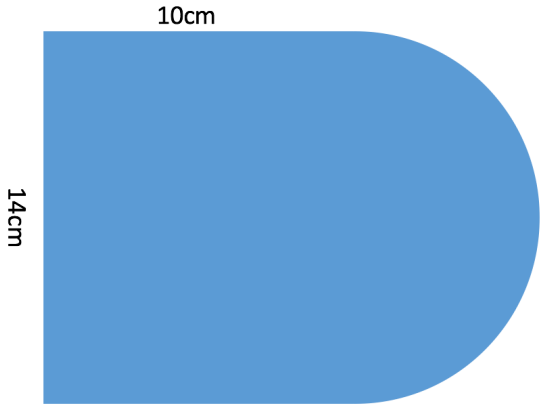
Using the Subtraction Method	Using the Subtraction Method

The best way to find the area of these irregular shapes is…

Using the Addition Method	Using the Addition Method
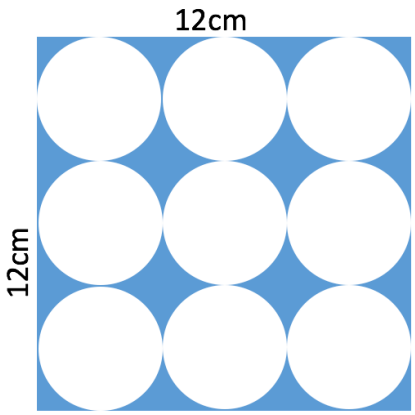	Make your own!
Using the Subtraction Method	Using the Subtraction Method